Name _____

Vocabulary

1.

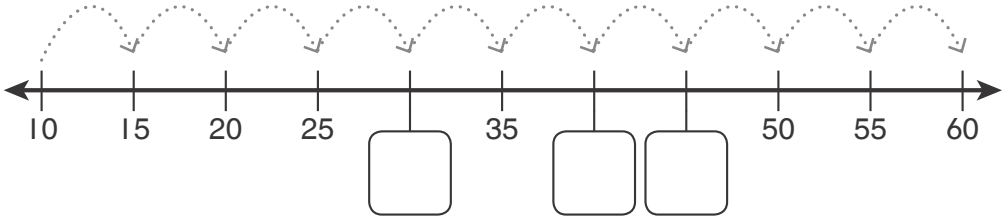

You can use a **number line** to **skip count** to find missing numbers. Look for a pattern. Skip count by 5s. Write the missing numbers.

The difference between each number is _____.

2.

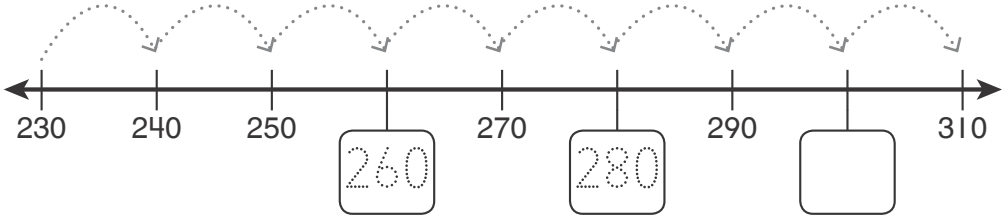

Look for a pattern. Skip count by 10s. Write the missing numbers.

The difference between each number is _____.

3.

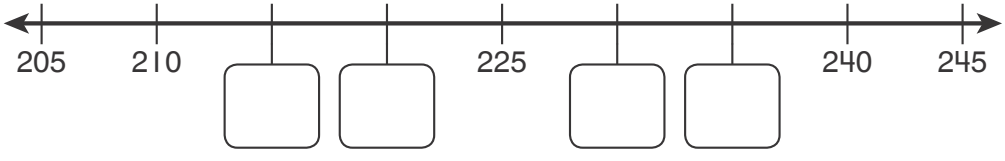

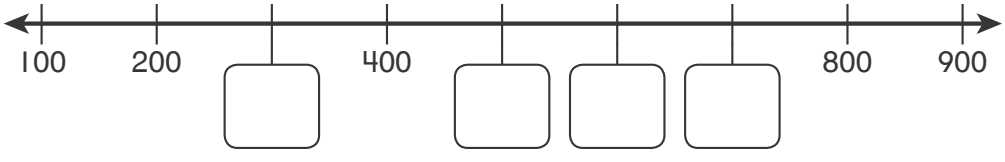

Skip count. Write the missing numbers.

On the Back!

4. Draw a number line. Start with 490. Use the number line to skip count by 10s. End at 600.

Copyright © by Savvas Learning Company LLC. All Rights Reserved.